A1 SOL Packet #4c

Alg 1 SOL Released Questions:

Linear Inequalities

Given the following information, answer the question on the next slide . . .

Frank works at a convenience store.

- **He earns $7.50 per hour when he works during the day.**
- **He earns $12.50 per hour when he works at night.**
- **He wants to earn at least $300 per week.**

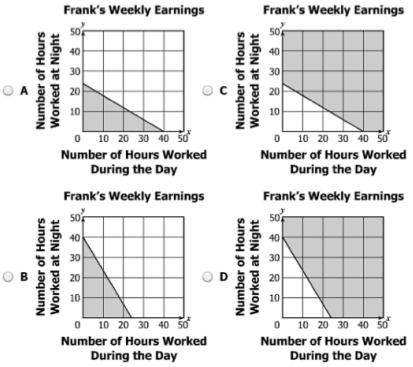

Which graph best represents this situation?

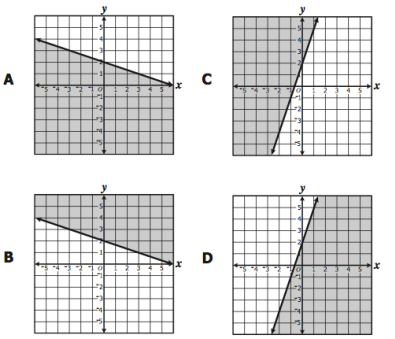

Which graph best represents the following inequality?

$$y \leq \frac{-1}{3}x + 2$$